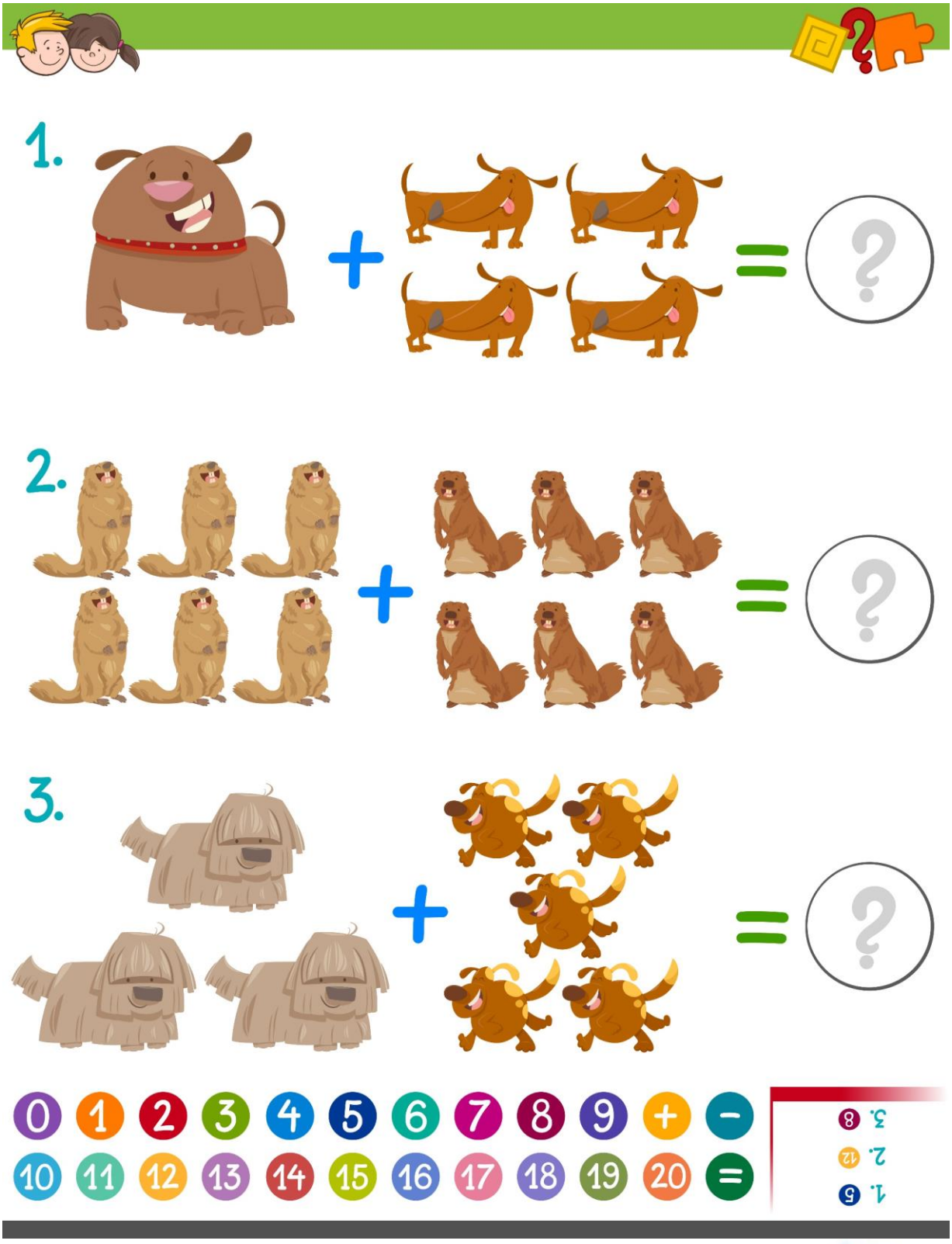

Qual é a soma?

Bebés & Crianças
Da gestação à infância, um guia para os pais!
@Todos os direitos reservados